COUNTING PRACTICE WITH COINS

Write the total value of each line.

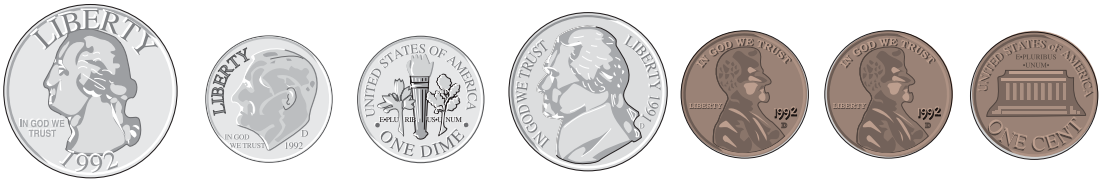

_____ ¢

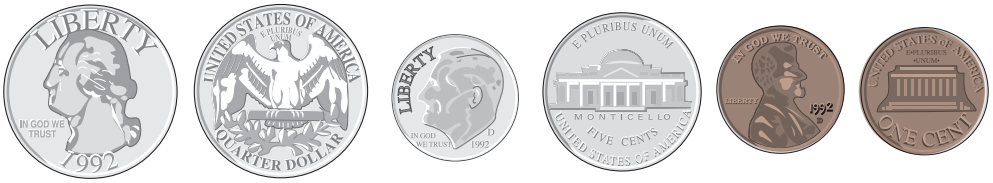

_____ ¢

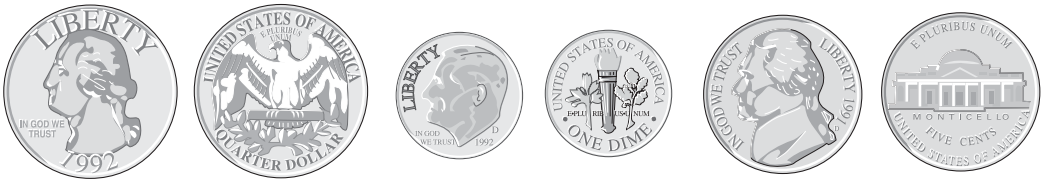

_____ ¢

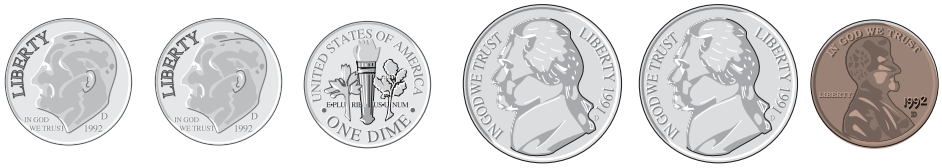

_____ ¢

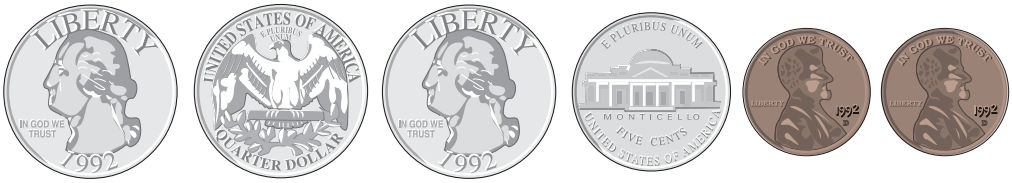

_____ ¢

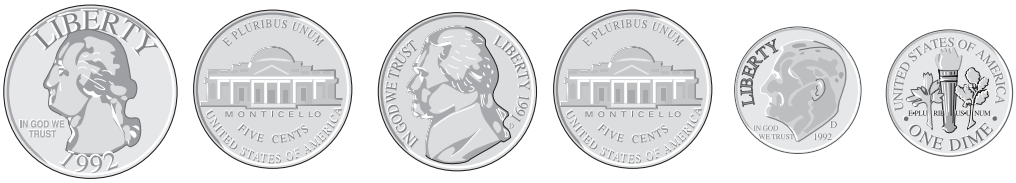

_____ ¢

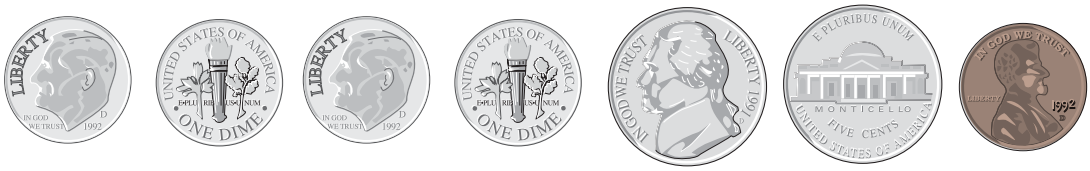

_____ ¢

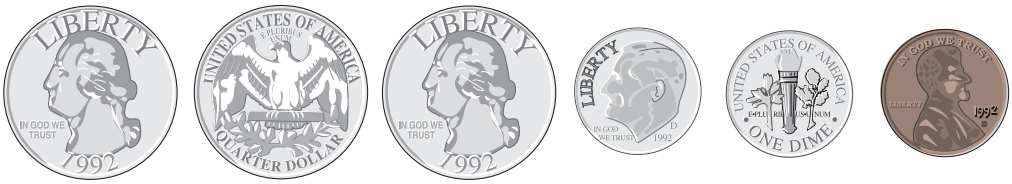

_____ ¢