LIFEPAC®

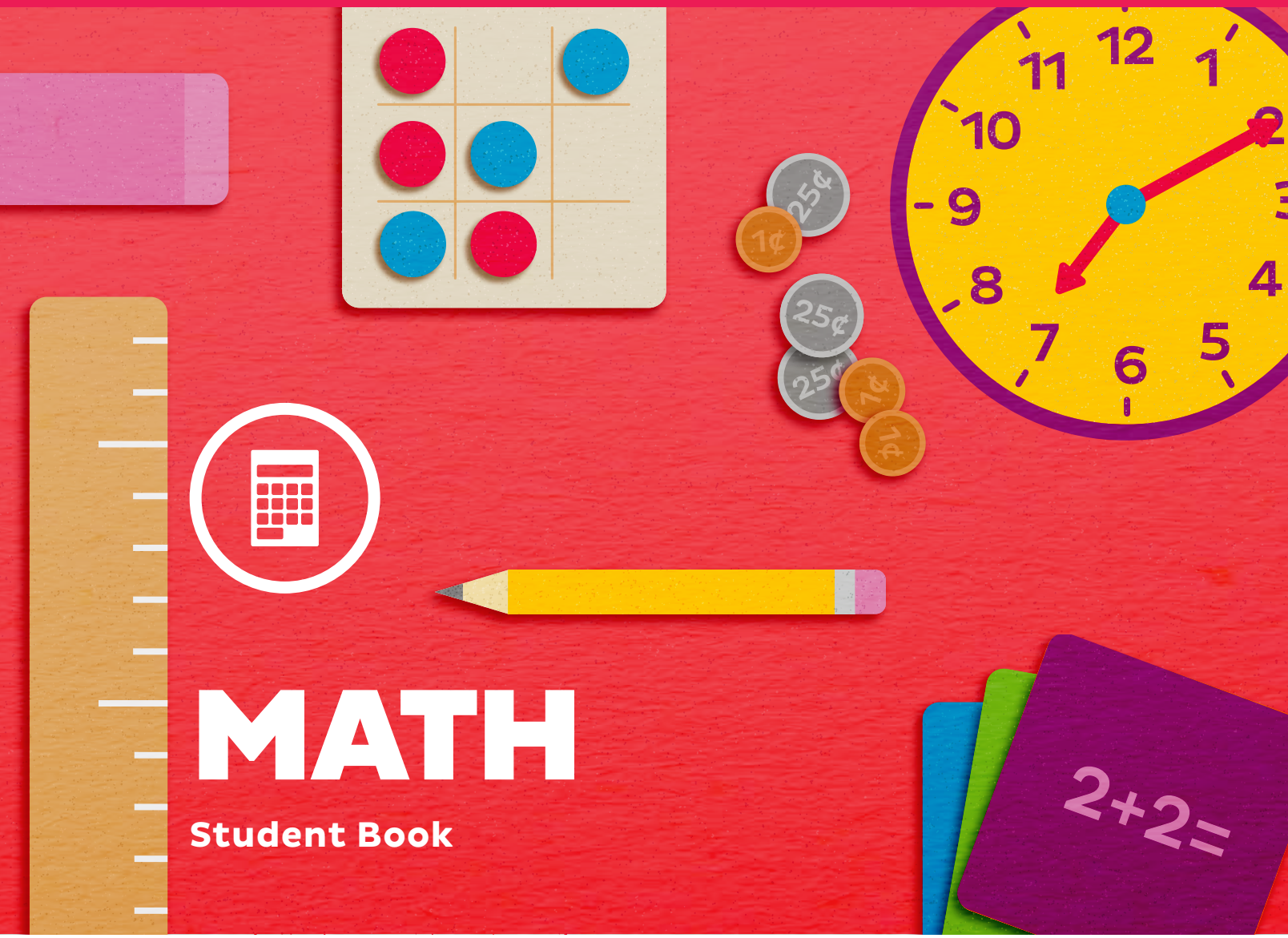

MATH

Student Book

1st Grade | Unit 2

Alpha Omega
PUBLICATIONS

ADD/SUBTRACT TO 10, SHAPES
MATH 102

Introduction |**1**

1. Addition Facts to 10 2
Self Test 1 |**6**

2. Subtraction Facts to 10 7
Self Test 2 |**11**

3. Ones' and Tens' Place 12
Add a One-Digit Number to 10 |**15**
Self Test 3 |**18**

4. Number Order to 99 19
Measurements |**24**
Shapes |**25**
Self Test 4 |**26**

5. Numbers as Words 27
Ordinal Numbers |**29**
Patterns and Sequencing |**30**
Self Test 5 |**34**

LIFEPAC Test |**Pull-out**

Alpha Omega PUBLICATIONS

804 N. 2nd Ave. E.
Rock Rapids, IA 51246-1759

© MCMXCVII by Alpha Omega Publications, Inc. All rights reserved.
LIFEPAC is a registered trademark of Alpha Omega Publications, Inc.

All trademarks and/or service marks referenced in this material are the property of their respective owners. Alpha Omega Publications, Inc. makes no claim of ownership to any trademarks and/or service marks other than their own and their affiliates, and makes no claim of affiliation to any companies whose trademarks may be listed in this material, other than their own.

Author:
Carol Bauler, B.A.

Editor:
Alan Christopherson, M.S.

Media Credits:
Page 1: © wenchiawang, iStock, Thinkstock;
24: © blueringmedia, iStock, Thinkstock.

Learn with our friends!

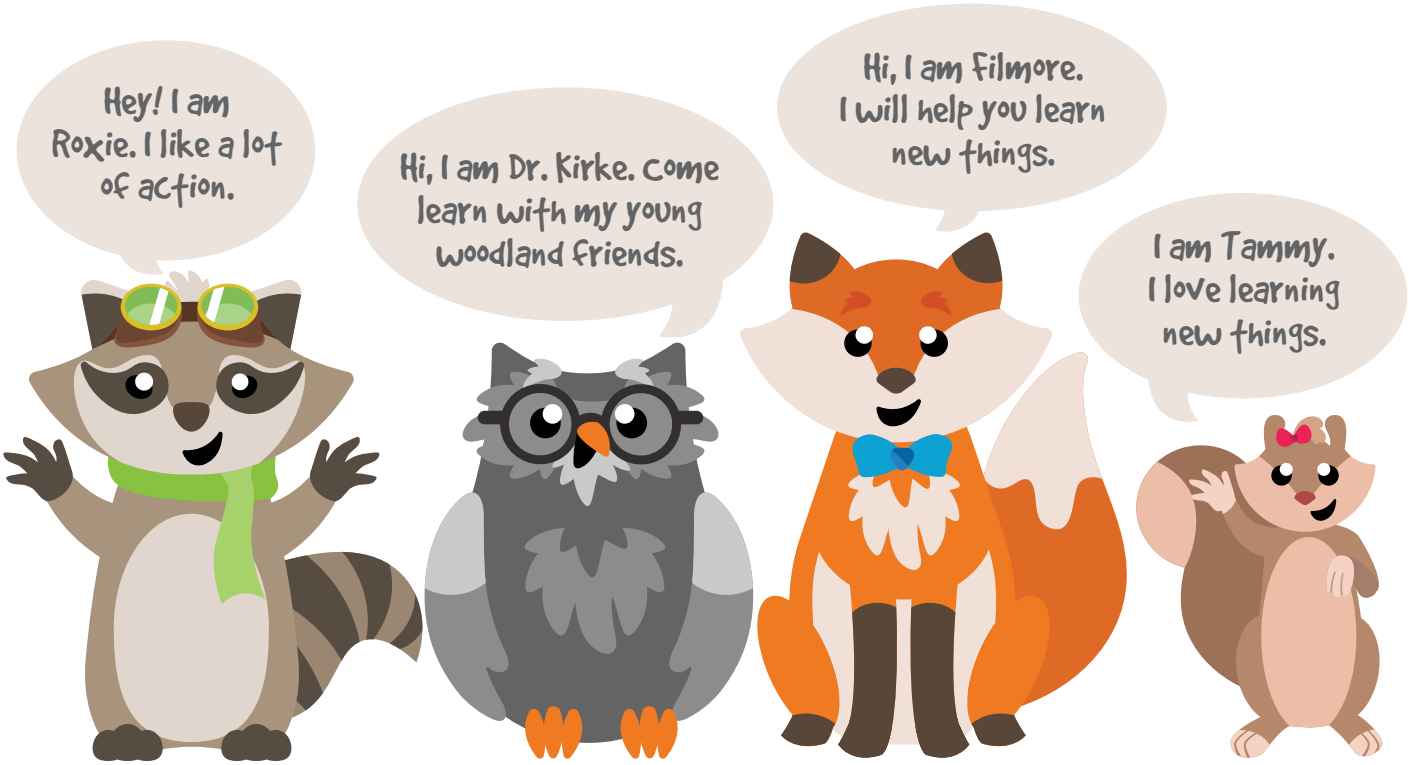

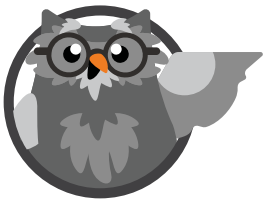

When you see me, I will help your teacher explain the exciting things you are expected to do.

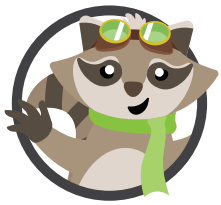

When you do actions with me, you will learn how to write, draw, match words, read, and much more.

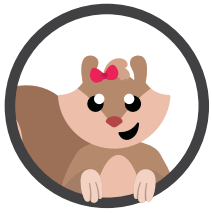

You and I will learn about matching words, listening, drawing, and other fun things in your lessons.

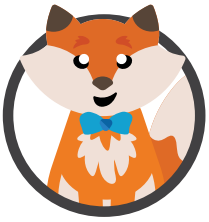

Follow me and I will show you new, exciting truths that will help you learn and understand what you study. Let's learn!

ADD/SUBTRACT TO 10, SHAPES

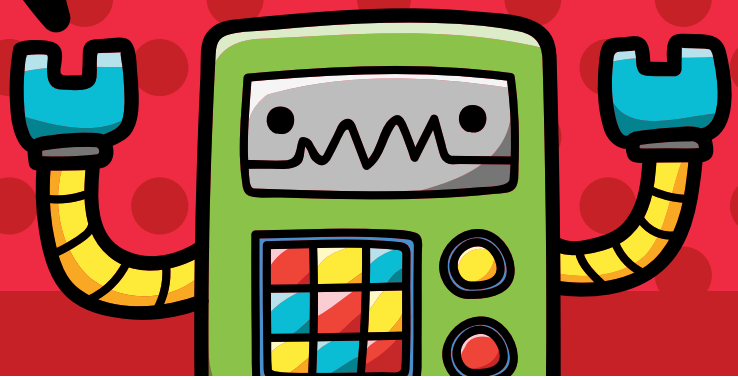

Objectives

Read these objectives. They will tell what you will be able to do when you have finished this LIFEPAC®.

1. I can add and subtract sets to 10.
2. I can tell the ones' place and the tens' place.
3. I can tell greater than and less than to 99.
4. I can learn to measure objects.
5. I can learn about flat and solid shapes.
6. I can write numbers as words.
7. I can recognize patterns and tell what comes next.

My name is

1. ADDITION FACTS TO 10

0 1 2 3 4 5 6 7 8 9 10

Write the number in the ☐.

1 + 6 = ☐	2 + 5 = ☐	3 + 3 = ☐	4 + 5 = ☐	6 + 3 = ☐	5 + 5 = ☐	1 + 3 = ☐	2 + 8 = ☐	7 + 3 = ☐
8 + 2 = ☐	5 + 0 = ☐	5 + 1 = ☐	5 + 3 = ☐	3 + 1 = ☐	6 + 4 = ☐	4 + 0 = ☐	8 + 1 = ☐	2 + 1 = ☐
1 + 8 = ☐	9 + 0 = ☐	7 + 1 = ☐	4 + 1 = ☐	2 + 2 = ☐	2 + 7 = ☐	8 + 0 = ☐	5 + 2 = ☐	3 + 6 = ☐
4 + 2 = ☐	6 + 2 = ☐	1 + 0 = ☐	2 + 4 = ☐	2 + 0 = ☐	9 + 1 = ☐	5 + 4 = ☐	3 + 0 = ☐	7 + 0 = ☐
3 + 5 = ☐	2 + 6 = ☐	1 + 1 = ☐	4 + 4 = ☐	7 + 2 = ☐	6 + 0 = ☐	1 + 9 = ☐	1 + 4 = ☐	3 + 7 = ☐
6 + 1 = ☐	4 + 3 = ☐	2 + 3 = ☐	4 + 6 = ☐	3 + 4 = ☐	3 + 2 = ☐	1 + 2 = ☐	1 + 7 = ☐	1 + 5 = ☐

Add the sets. Write the fact.

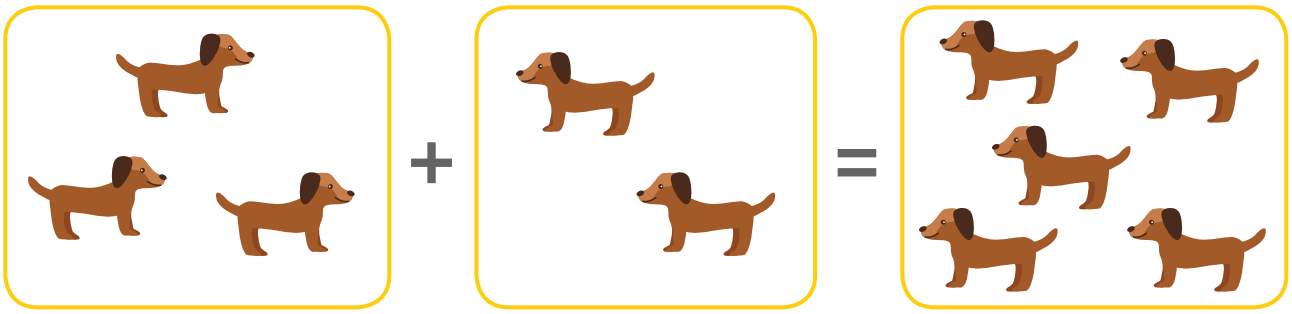

Number Fact: 3 + 2 = 5

$$\begin{array}{r} 3 \\ +\ 2 \\ \hline 5 \end{array}$$

Add the sets. Write the fact.

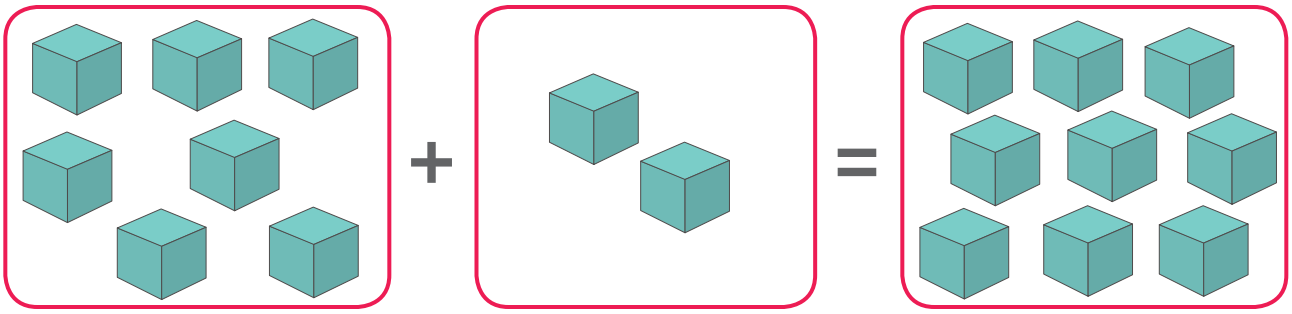

Number Fact: 7 + 2 = 9

$$\begin{array}{r} + \\ \hline \end{array}$$

Add the sets. Write the fact.

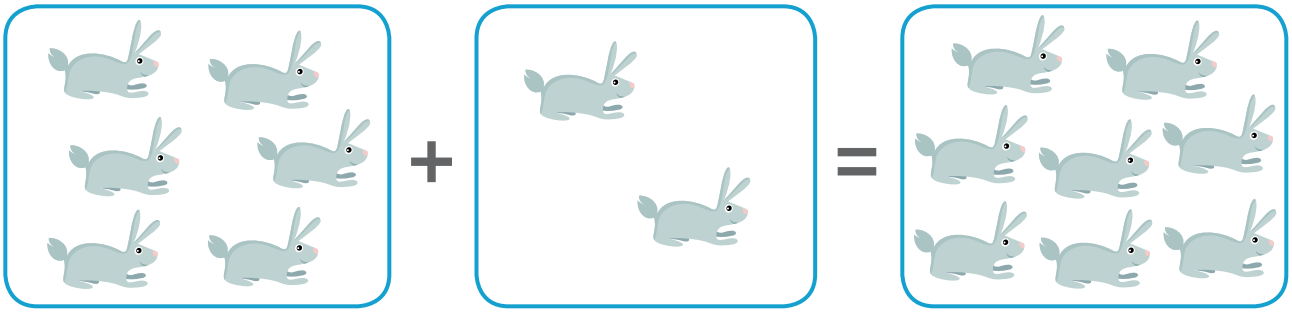

Number Fact: _____ + _____ = _____

$$\begin{array}{r} + \\ \hline \end{array}$$

Add the sets. Write the facts.

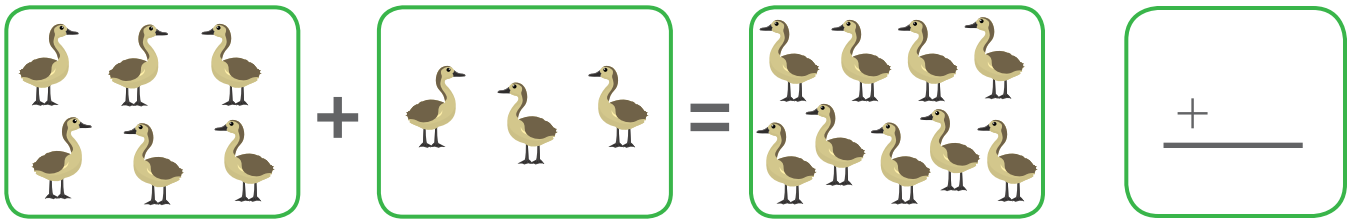

_____ + _____ = _____

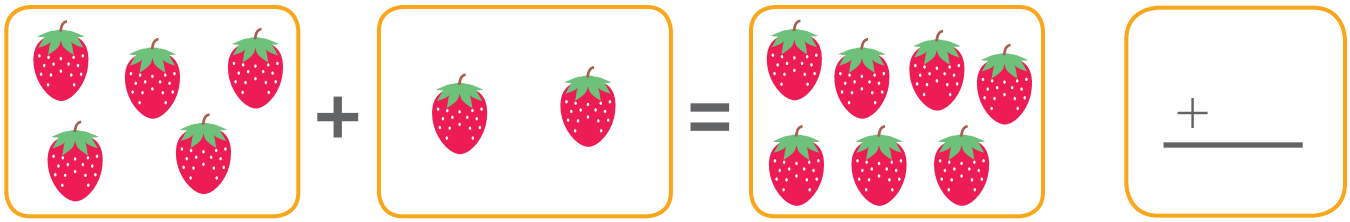

_____ + _____ = _____

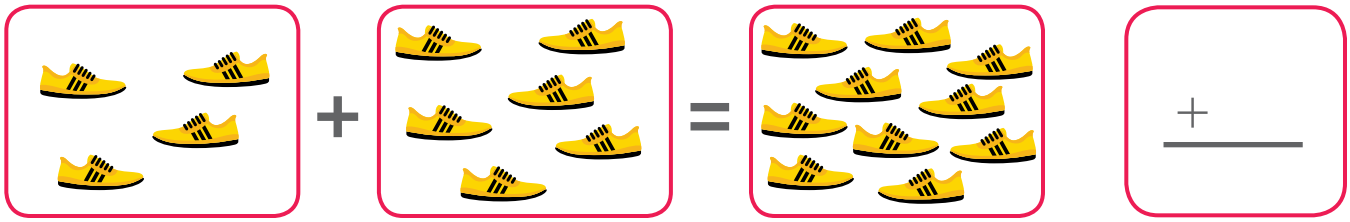

_____ + _____ = _____

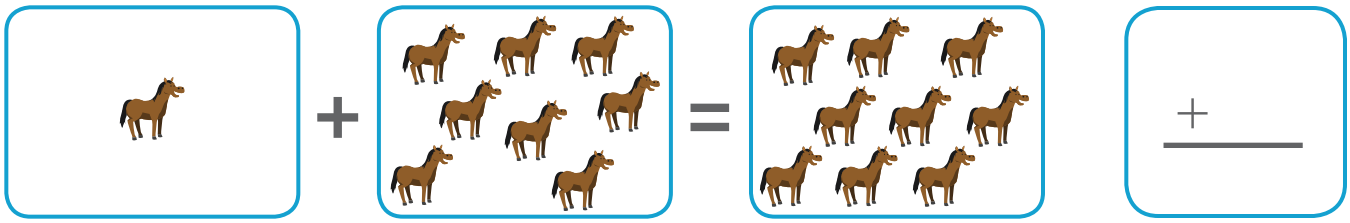

_____ + _____ = _____

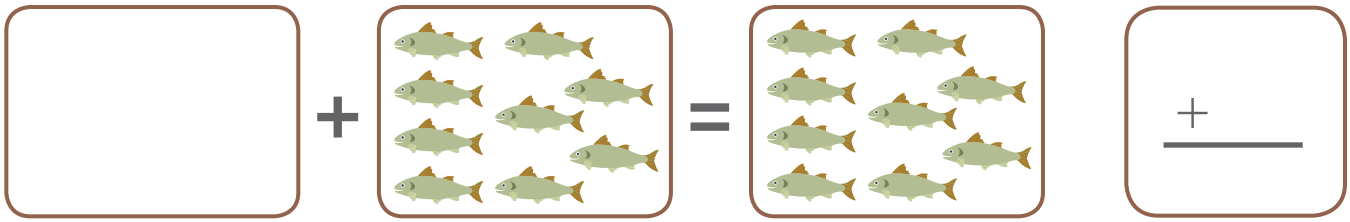

_____ + _____ = _____

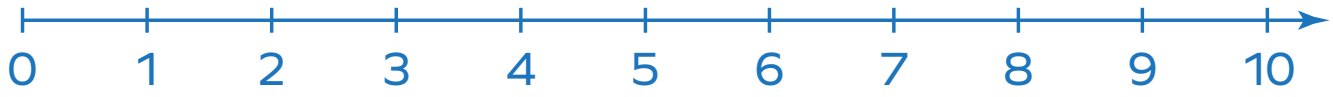

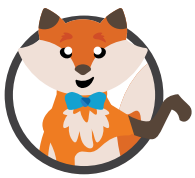

Write the number on the line.

4 + 3 = _____	4 + 0 = _____	2 + 8 = _____	1 + 0 = _____
3 + 0 = _____	2 + 7 = _____	4 + 2 = _____	2 + 4 = _____
7 + 2 = _____	7 + 1 = _____	3 + 3 = _____	6 + 1 = _____
1 + 9 = _____	5 + 3 = _____	1 + 2 = _____	4 + 5 = _____
8 + 1 = _____	3 + 4 = _____	1 + 8 = _____	2 + 1 = _____
9 + 0 = _____	2 + 0 = _____	5 + 4 = _____	8 + 2 = _____
3 + 1 = _____	5 + 5 = _____	3 + 7 = _____	6 + 0 = _____
1 + 5 = _____	8 + 0 = _____	4 + 1 = _____	5 + 1 = _____
6 + 2 = _____	1 + 7 = _____	1 + 6 = _____	4 + 6 = _____
7 + 3 = _____	2 + 6 = _____	2 + 3 = _____	3 + 6 = _____
2 + 5 = _____	1 + 3 = _____	5 + 2 = _____	4 + 4 = _____
5 + 0 = _____	6 + 3 = _____	6 + 4 = _____	2 + 2 = _____
3 + 5 = _____	7 + 0 = _____	9 + 1 = _____	3 + 2 = _____
1 + 1 = _____			1 + 4 = _____

Before you take the Self Test, study what you have read and done. The Self Test will check what you remember.

SELF TEST 1

Each answer = 1 point

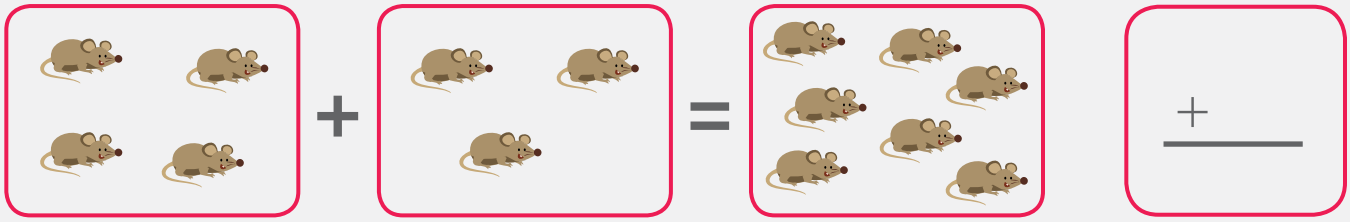

Add the sets. Write the facts.

____ + ____ = ____

1 + 3 =	1 + 7 =	2 + 2 =	2 + 4 =	2 + 6 =	3 + 0 =	3 + 3 =	4 + 5 =	4 + 4 =
5 + 5 =	5 + 3 =	6 + 2 =	6 + 4 =	7 + 3 =	7 + 1 =	8 + 2 =	9 + 0 =	9 + 1 =

1 + 0 = ____
1 + 6 = ____
2 + 5 = ____
2 + 3 = ____
3 + 6 = ____

4 + 0 = ____
4 + 6 = ____
5 + 2 = ____
5 + 4 = ____
6 + 3 = ____

6 + 1 = ____
7 + 2 = ____
7 + 0 = ____
8 + 1 = ____
9 + 1 = ____

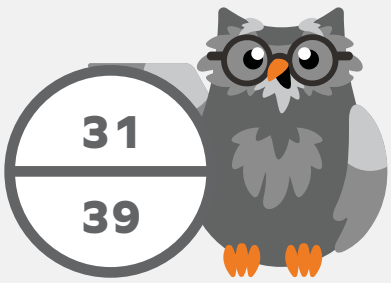

✔ Teacher Check

____ ____
Initial Date

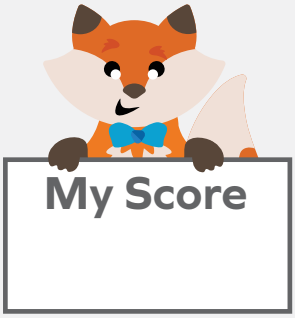

Alpha Omega
PUBLICATIONS

804 N. 2nd Ave. E.
Rock Rapids, IA 51246-1759

800-622-3070
www.aop.com

MAT0102 – Feb '17 Printing

ISBN 978-0-86717-422-9

9 780867 174229