LIFEPAC®

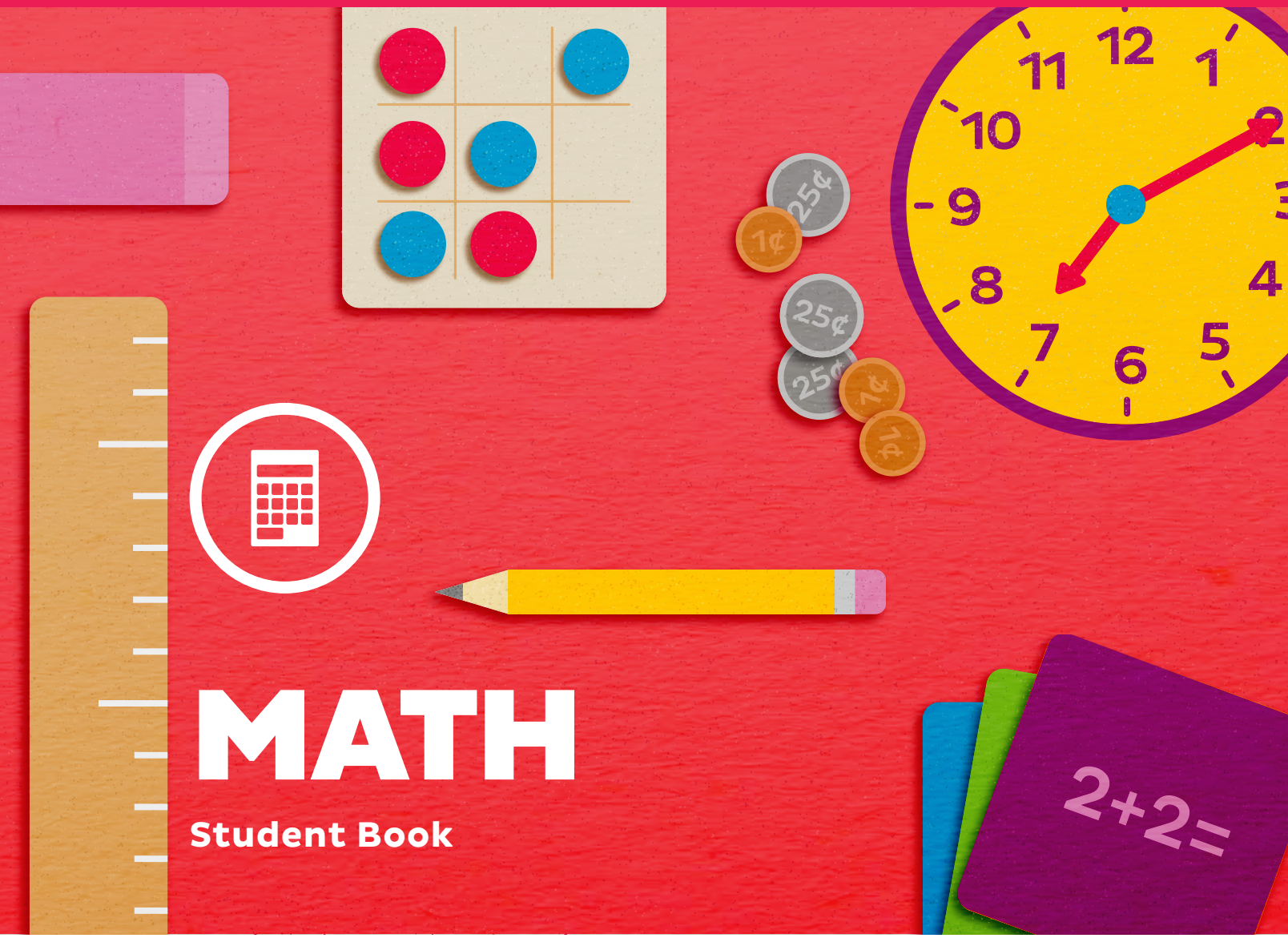


# MATH

## Student Book

**1st Grade** | Unit 4

Alpha Omega
PUBLICATIONS

# ADD TO 18, MONEY, MEASUREMENT
## MATH 104


Introduction |**1**

**1. Addition Facts to 18** ..... 2
Self Test 1 |**8**

**2. Skip Counting** ..... 9
Even and Odd Numbers |**11**
Self Test 2 |**15**

**3. Numbers as Words** ..... 16
Place Value |**19**
Self Test 3 |**23**

**4. Pennies and Dimes** ..... 24
Self Test 4 |**28**

**5. Shapes and Measurements** ..... 29
Self Test 5 |**34**

LIFEPAC Test |**Pull-out**



Alpha Omega
PUBLICATIONS

**804 N. 2nd Ave. E.**
**Rock Rapids, IA 51246-1759**



© MCMXCVII by Alpha Omega Publications, Inc.
All rights reserved.
LIFEPAC is a registered trademark of Alpha Omega Publications, Inc.

All trademarks and/or service marks referenced in this material are the property of their respective owners. Alpha Omega Publications, Inc. makes no claim of ownership to any trademarks and/or service marks other than their own and their affiliates, and makes no claim of affiliation to any companies whose trademarks may be listed in this material, other than their own.



**Author:**
Carol Bauler, B.A.

**Editor:**
Alan Christopherson, M.S.



**Media Credits:**
**Page 1:** © wenchiawang, iStock, Thinkstock; **6:** © kazberry, iStock, Thinkstock; **32:** © Volha Hlinskaya, iStock, Thinkstock; © RobinOlimb, iStock, Thinkstock.

## Learn with our friends!

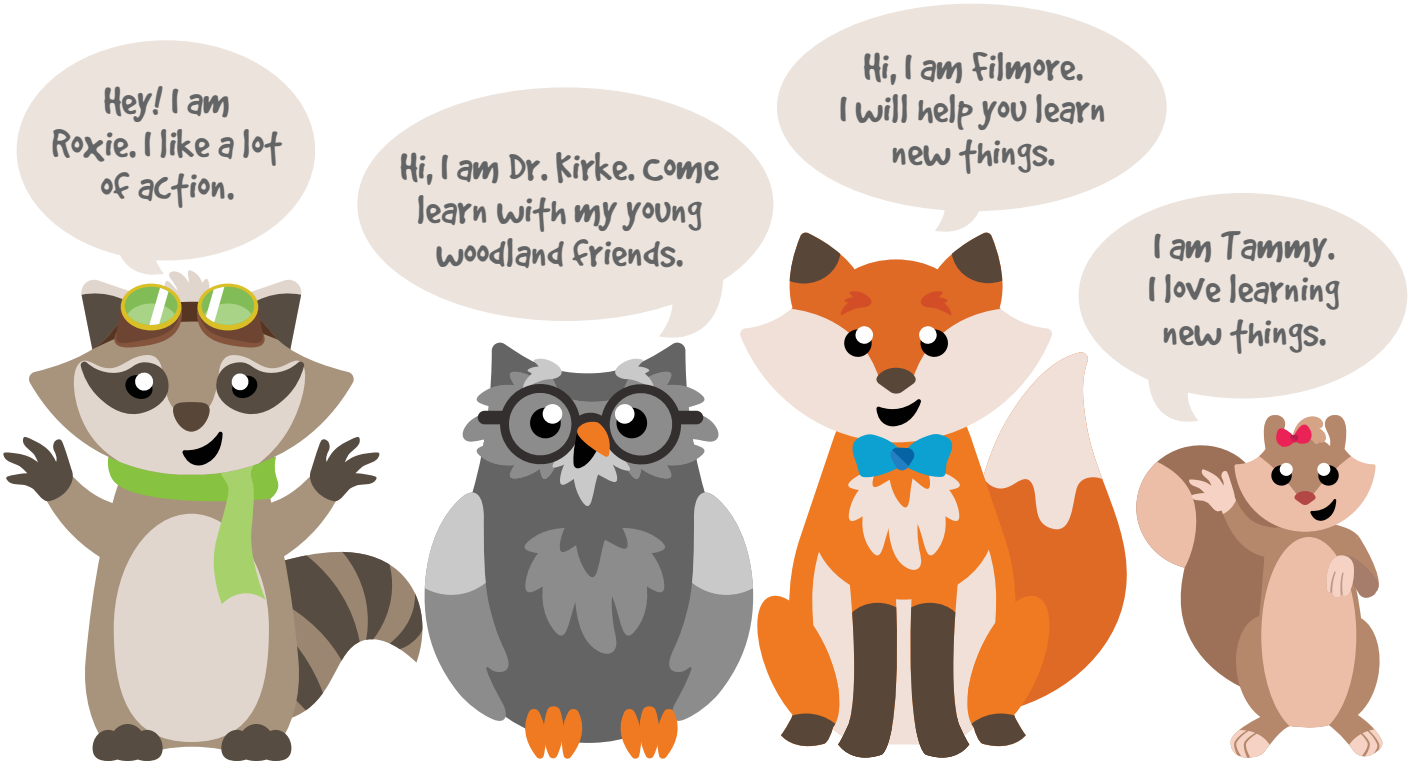


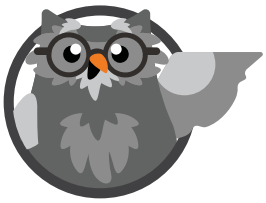

When you see me, I will help your teacher explain the exciting things you are expected to do.

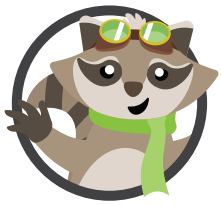

When you do actions with me, you will learn how to write, draw, match words, read, and much more.

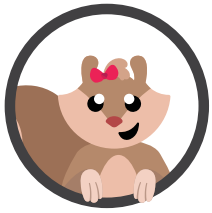

You and I will learn about matching words, listening, drawing, and other fun things in your lessons.

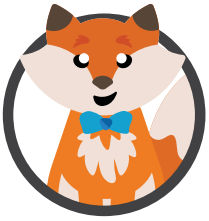

Follow me and I will show you new, exciting truths that will help you learn and understand what you study. Let's learn!

# ADD TO 18, MONEY, MEASUREMENT

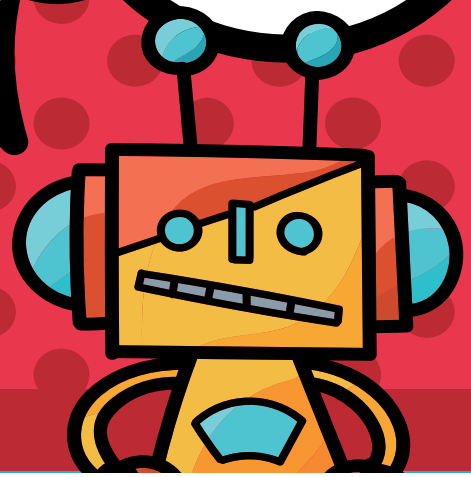

## Objectives

**Read these objectives.** They will tell what you will be able to do when you have finished this LIFEPAC®.

1. I can add to 18.
2. I can skip count by 2's and 10's.
3. I can learn about even and odd numbers.
4. I can learn place value.
5. I can count pennies and dimes.
6. I can measure objects and use a ruler.
7. I can recognize flat and solid shapes.

**My name is**

_____

_____

# 1. ADDITION FACTS TO 18

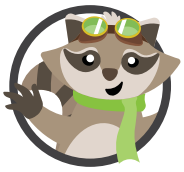

**Count to 18 on the number line.**

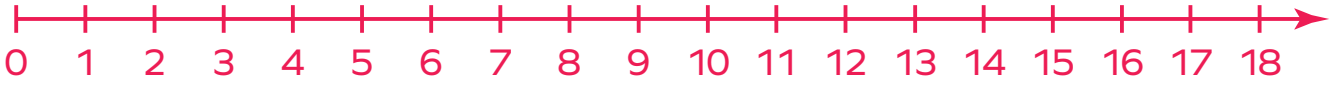


We can add on the number line.

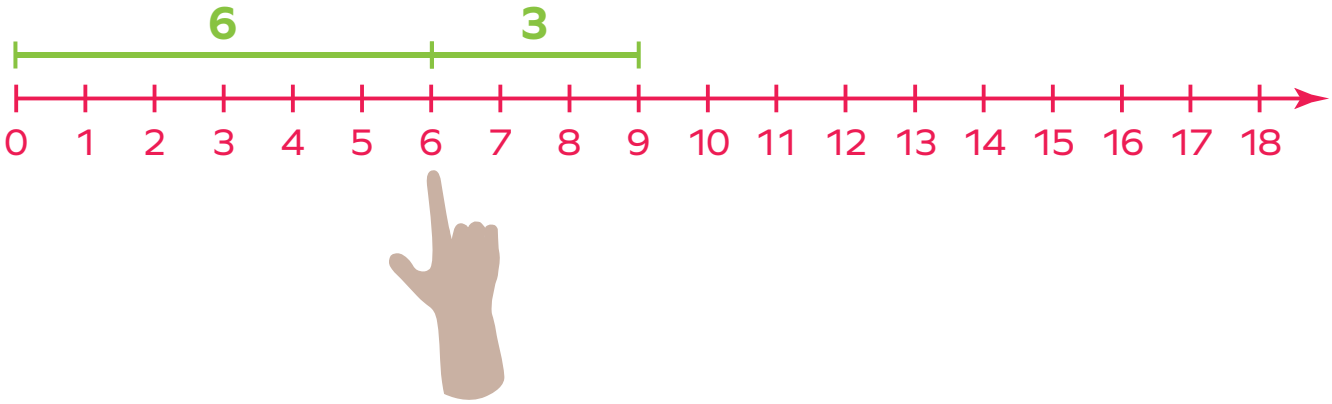

We can add 6 + 3 = 9.

Count to 6 and put your finger on the 6.

Count 3 more.

We have counted to 9 on the number line.

We can say that 6 + 3 = 9.

**We can find facts to 18 on the number line.**

## Add on the number line.

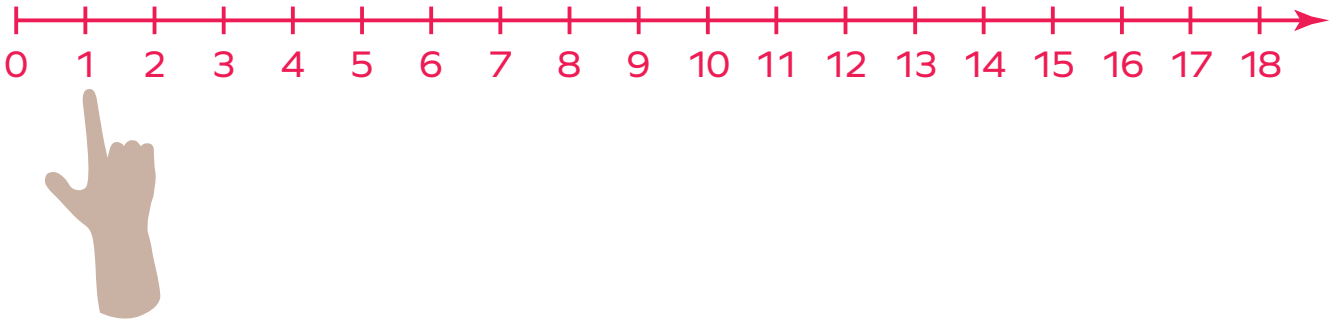


**Put your finger on the 1 and ...**

**count 1 more.**

1 + 1 = ___?___

We have counted to _____ on the number line.

We can say that 1 + 1 = _____ .

**count 2 more.**

1 + 2 = ___?___

We have counted to _____ on the number line.

We can say that 1 + 2 = _____ .

**count 3 more.**

1 + 3 = ___?___

We have counted to _____ on the number line.

We can say that 1 + 3 = _____ .

**count 4 more.**

1 + 4 = ___?___

We have counted to _____ on the number line.

We can say that 1 + 4 = _____ .

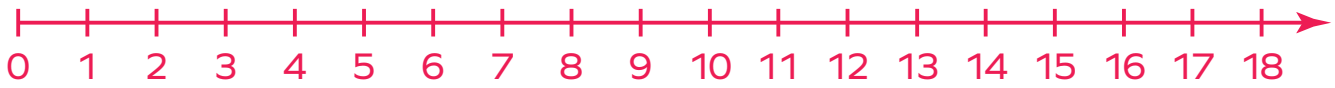


**Use the number line for the facts.**
**Write the number in the ☐.**

| | | | | | | | | | |
|---|---|---|---|---|---|---|---|---|---|
| 1 + 0 = ☐ | 1 + 1 = ☐ | 1 + 2 = ☐ | 1 + 3 = ☐ | 1 + 4 = ☐ | 1 + 5 = ☐ | 1 + 6 = ☐ | 1 + 7 = ☐ | 1 + 8 = ☐ | 1 + 9 = ☐ |
| 2 + 0 = ☐ | 2 + 1 = ☐ | 2 + 2 = ☐ | 2 + 3 = ☐ | 2 + 4 = ☐ | 2 + 5 = ☐ | 2 + 6 = ☐ | 2 + 7 = ☐ | 2 + 8 = ☐ | 2 + 9 = ☐ |
| 3 + 0 = ☐ | 3 + 1 = ☐ | 3 + 2 = ☐ | 3 + 3 = ☐ | 3 + 4 = ☐ | 3 + 5 = ☐ | 3 + 6 = ☐ | 3 + 7 = ☐ | 3 + 8 = ☐ | 3 + 9 = ☐ |
| 4 + 0 = ☐ | 4 + 1 = ☐ | 4 + 2 = ☐ | 4 + 3 = ☐ | 4 + 4 = ☐ | 4 + 5 = ☐ | 4 + 6 = ☐ | 4 + 7 = ☐ | 4 + 8 = ☐ | 4 + 9 = ☐ |

| | | | | | | | | | |
|---|---|---|---|---|---|---|---|---|---|
| 5 | 5 | 5 | 5 | 5 | 5 | 5 | 5 | 5 | 5 |
| + 0 | + 1 | + 2 | + 3 | + 4 | + 5 | + 6 | + 7 | + 8 | + 9 |
| | | | | | | | | | |

| | | | | | | | | | |
|---|---|---|---|---|---|---|---|---|---|
| 6 | 6 | 6 | 6 | 6 | 6 | 6 | 6 | 6 | 6 |
| + 0 | + 1 | + 2 | + 3 | + 4 | + 5 | + 6 | + 7 | + 8 | + 9 |
| | | | | | | | | | |

| | | | | | | | | | |
|---|---|---|---|---|---|---|---|---|---|
| 7 | 7 | 7 | 7 | 7 | 7 | 7 | 7 | 7 | 7 |
| + 0 | + 1 | + 2 | + 3 | + 4 | + 5 | + 6 | + 7 | + 8 | + 9 |
| | | | | | | | | | |

| | | | | | | | | | |
|---|---|---|---|---|---|---|---|---|---|
| 8 | 8 | 8 | 8 | 8 | 8 | 8 | 8 | 8 | 8 |
| + 0 | + 1 | + 2 | + 3 | + 4 | + 5 | + 6 | + 7 | + 8 | + 9 |
| | | | | | | | | | |

| | | | | | | | | | |
|---|---|---|---|---|---|---|---|---|---|
| 9 | 9 | 9 | 9 | 9 | 9 | 9 | 9 | 9 | 9 |
| + 0 | + 1 | + 2 | + 3 | + 4 | + 5 | + 6 | + 7 | + 8 | + 9 |
| | | | | | | | | | |

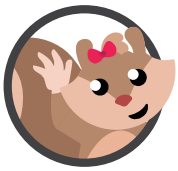

**Listen and write.**

| | | | |
|---|---|---|---|
| | | | |
| | | | |
| | | | |

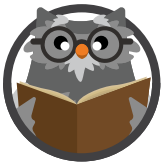

**Read the story.**

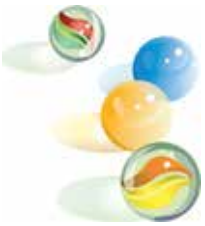

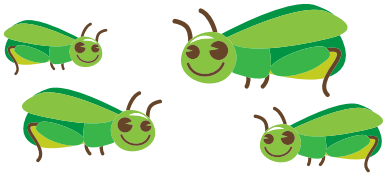

**Write and work.**

John had 8 marbles.
Larry had 5 marbles.

Together they had _____ marbles.

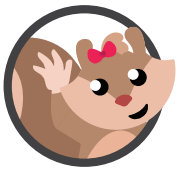

Jean counted 9 grasshoppers.
Lisa counted 6 grasshoppers.

Together they counted _____ grasshoppers.

## Add and subtract. Name your picture.

_____

## Color all facts that equal ...

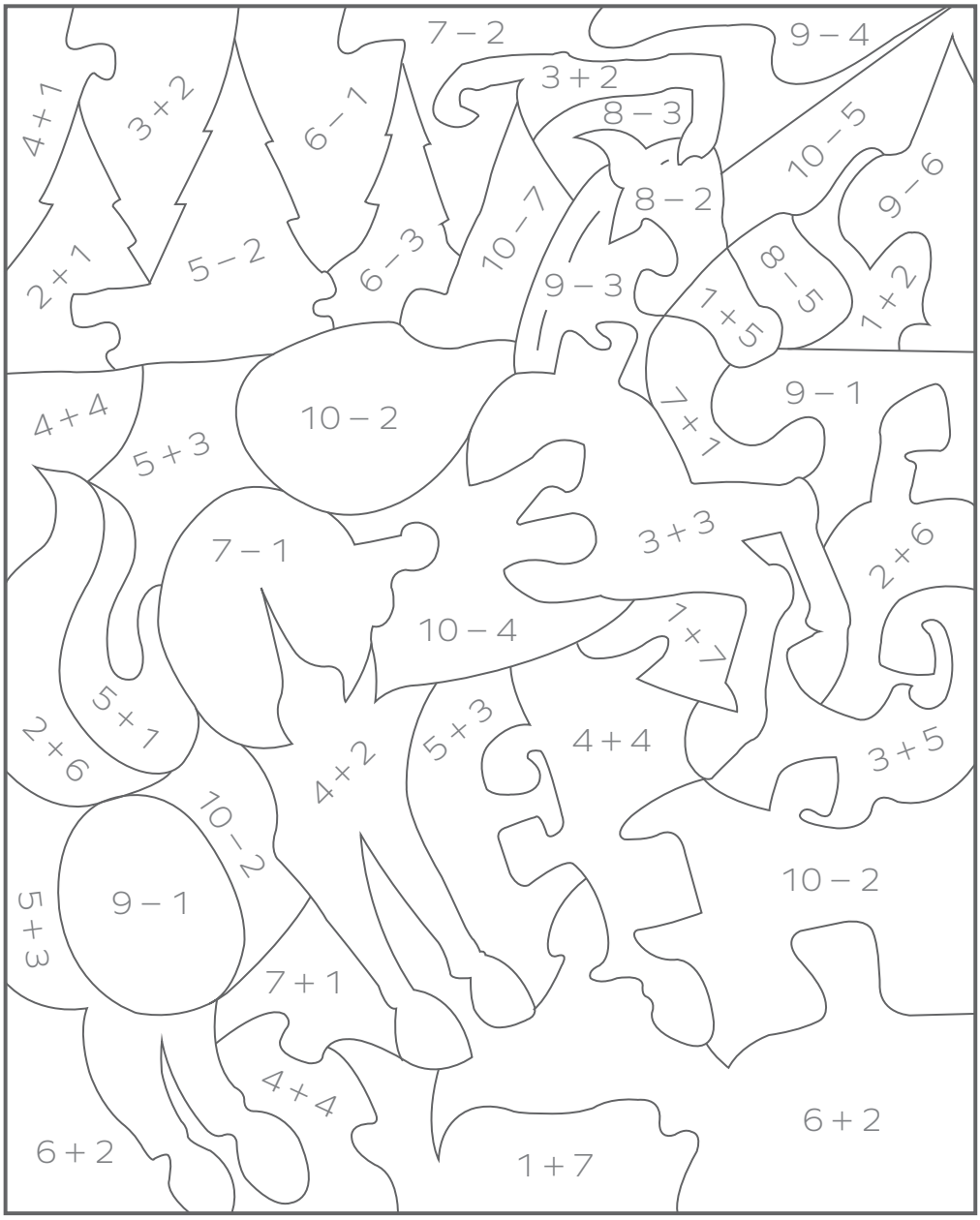

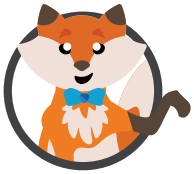

**3** green.
**5** blue.
**6** red.
**8** brown.

**Before you take the Self Test, study what you have read and done.** The Self Test will check what you remember.

# SELF TEST 1

**Each answer =** 1 point

0 1 2 3 4 5 6 7 8 9 10 11 12 13 14 15 16 17 18

**Write the answer in the ☐.**

| | | | | | | |
|---|---|---|---|---|---|---|
| 6 + 6 = ☐ | 7 + 6 = ☐ | 8 + 5 = ☐ | 9 + 3 = ☐ | 6 + 8 = ☐ | 9 + 9 = ☐ | 6 + 7 = ☐ |
| 7 + 7 = ☐ | 8 + 6 = ☐ | 9 + 4 = ☐ | 5 + 7 = ☐ | 9 + 2 = ☐ | 6 + 5 = ☐ | 7 + 4 = ☐ |

| | | |
|---|---|---|
| 3 + 8 = ☐ | 6 + 9 = ☐ | 7 + 5 = ☐ |
| 5 + 6 = ☐ | 8 + 8 = ☐ | 8 + 4 = ☐ |
| 7 + 8 = ☐ | 4 + 7 = ☐ | 9 + 8 = ☐ |

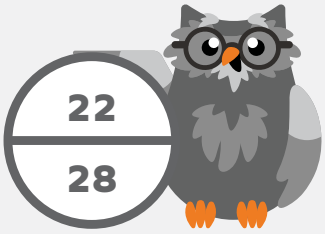

**Listen and write.**

| | | | |
|---|---|---|---|
| | | | |
| | | | |

✔ Teacher Check

Initial Date

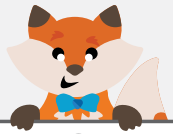

**My Score**

Alpha Omega
PUBLICATIONS

804 N. 2nd Ave. E.
Rock Rapids, IA 51246-1759

**800-622-3070**
**www.aop.com**

MAT0104 – Feb '17 Printing

ISBN 978-0-86717-424-3

9 780867 174243